Roman numerals

1 Match the numbers to the Roman numerals.

1	L
5	C
10	V
50	X
100	I

2 Write each number in Roman numerals.

a) 7 ☐ **d)** 55 ☐ **g)** 17 ☐

b) 12 ☐ **e)** 72 ☐ **h)** 41 ☐

c) 23 ☐ **f)** 89 ☐ **i)** 27 ☐

3

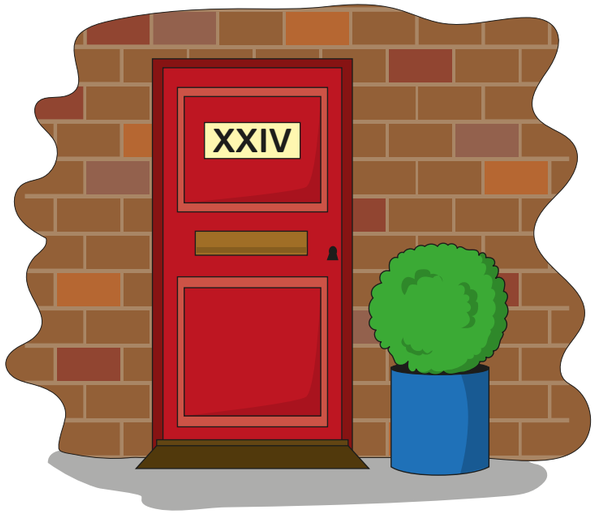

Eva lives in this house.

What number does Eva live at?

Eva lives at number ☐

4

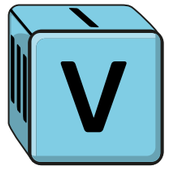

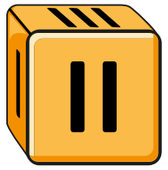

Jack rolls 2 6-sided dice.

What is Jack's total score? ☐

Alex rolls the same 2 dice and gets two different numbers.

Her score is the same as Jack's.

What numbers could Alex have rolled?

☐ and ☐

© White Rose Maths 2019

5 Write the Roman numeral in numerals and words.

a) XXIV ☐ _____

b) LXXI ☐ _____

c) LXVIII ☐ _____

d) XCVI ☐ _____

e) XXVIII ☐ _____

f) XCI ☐ _____

6 Each diagram should show a number in numerals, words and Roman numerals. Complete the diagrams.

a)

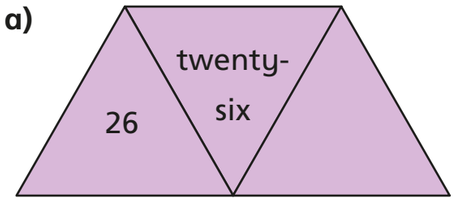

c)

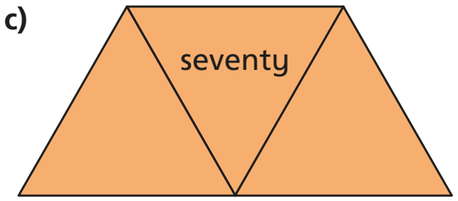

b)

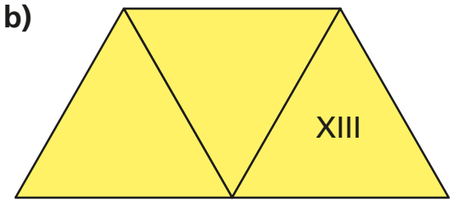

d)

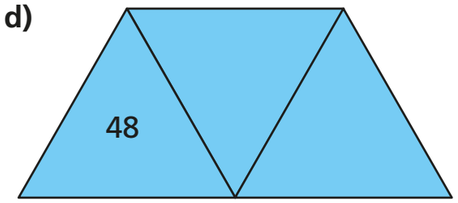

7 Complete the function machines.

a) LXI → + 1 → ☐

b) LXI → + 10 → ☐

c) XVII → + 10 → ☐

d) LXXV → – 1 → ☐

e) LIX → – 1 → ☐

f) XIV → – 10 → ☐

g) LXXVII → + 10 → ☐

8 Complete the calculation.

XXIX + ☐ = LXI + ☐

How many other calculations can you write that give the same total?

Compare your answers with a partner.

© White Rose Maths 2019